FRACTION OF A SHAPE

KS1 – 2001 Paper

1.

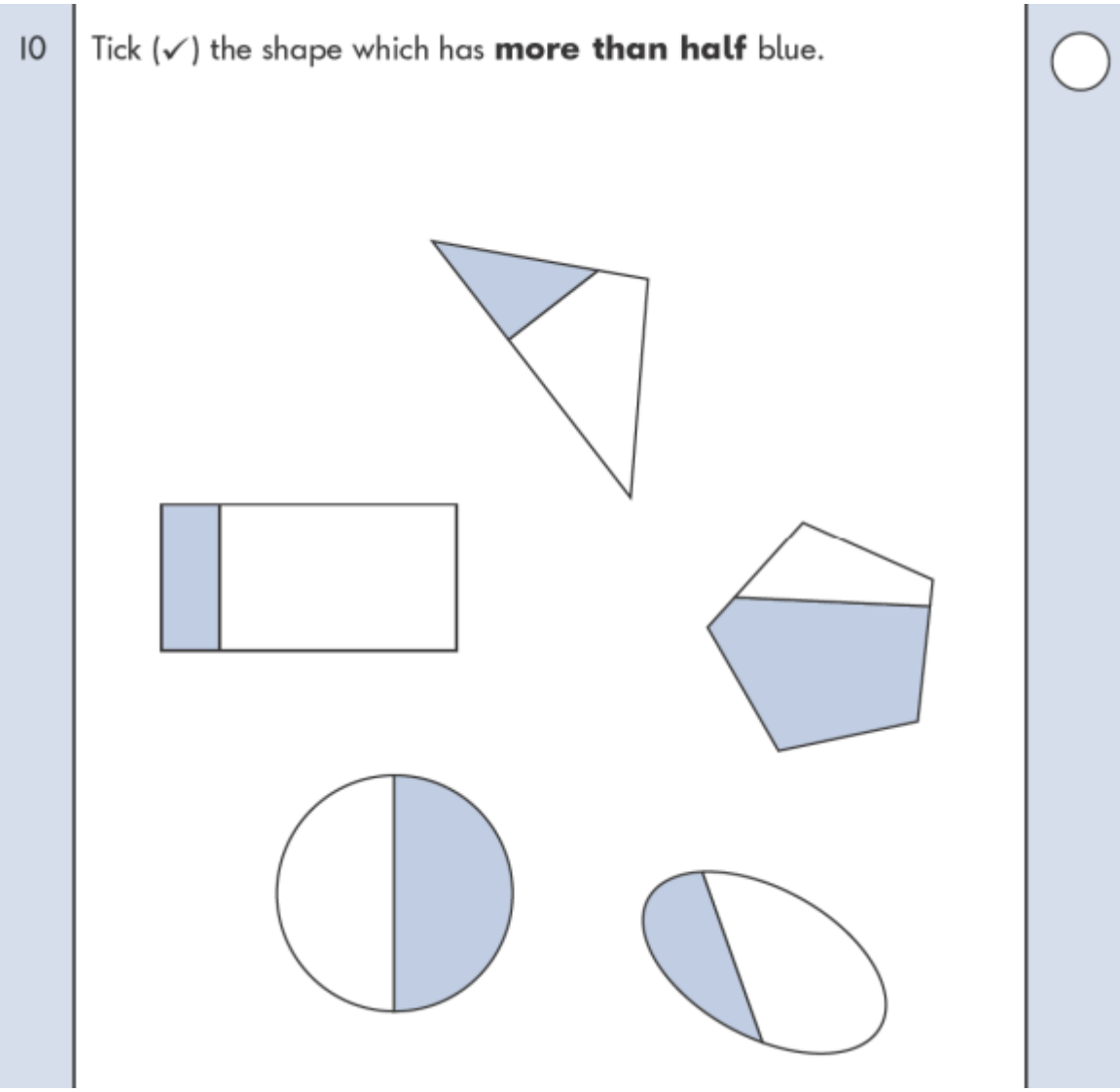


KS1 – 2005 Paper 1

2.

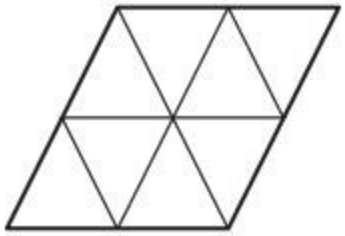

13 Colour $\frac{1}{2}$ of this shape.

KS1 – 2009 Paper 2

3.

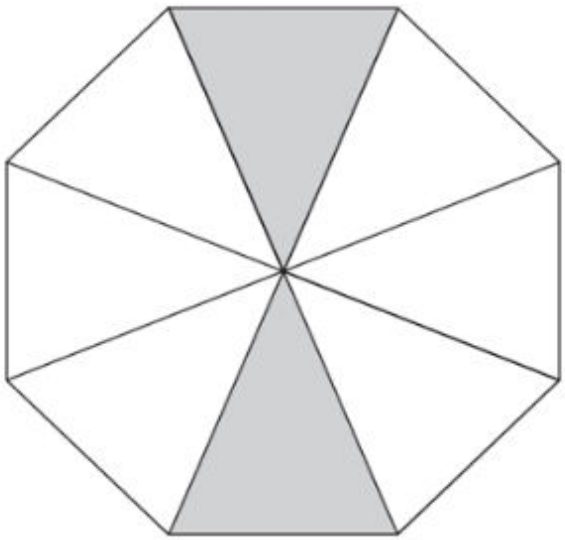

25 This shape is divided into equal parts.

What fraction of this shape is shaded?

KS1 – 2016 Paper – Reasoning (Second)

4.

**27** Shade the fractions of the shapes.

Shade $\frac{1}{2}$

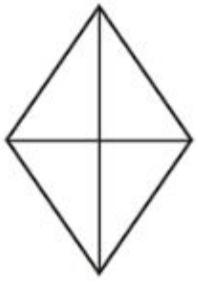

Shade $\frac{3}{4}$

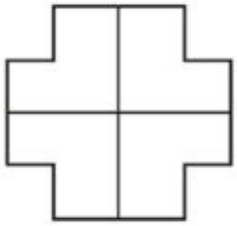

Shade $\frac{1}{3}$

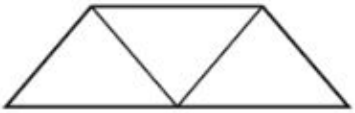

2 marks

KS1 – 2017 Paper – Reasoning

5.

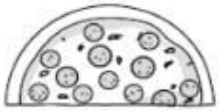

**17** Ben ate half a pizza.

Which fraction shows the amount he ate?

Circle it.

$\frac{1}{4}$ $\frac{1}{3}$ $\frac{2}{4}$ $\frac{3}{4}$

1 mark

KS1 – 2018 Paper – Reasoning

6.

**8**

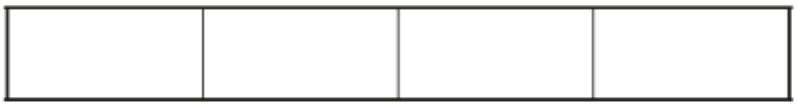

Shade $\frac{3}{4}$ of this shape.

1 mark

KS1 – 2017 Paper – Reasoning

7.

**24**

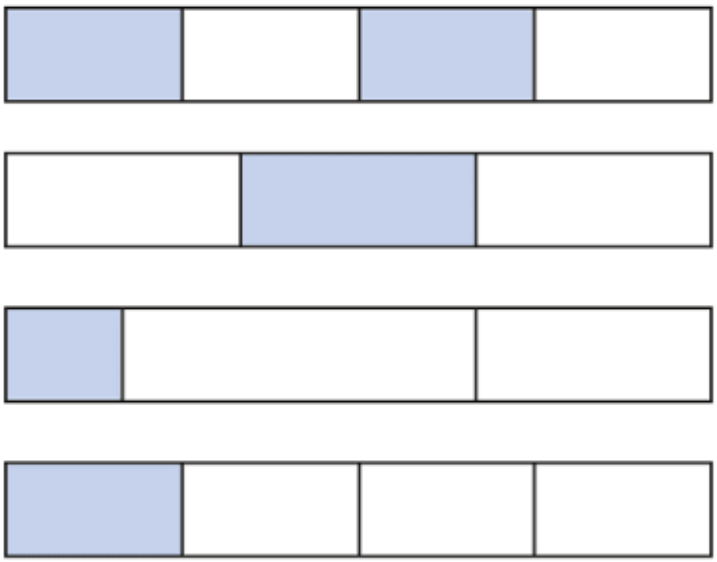

Tick the shape that has exactly $\frac{1}{3}$ shaded.

1 mark